Trabalho de Cristalografia I – Descrever as formas cristalinas de A a H;

A

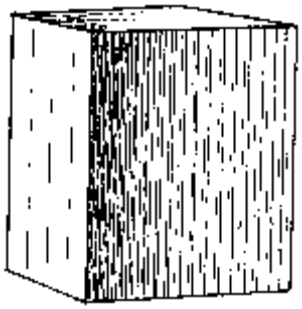

B

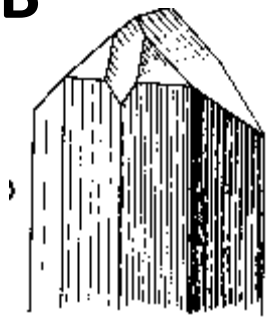

C

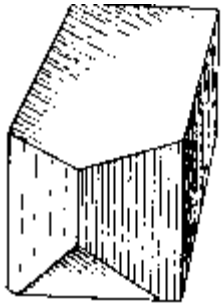

D

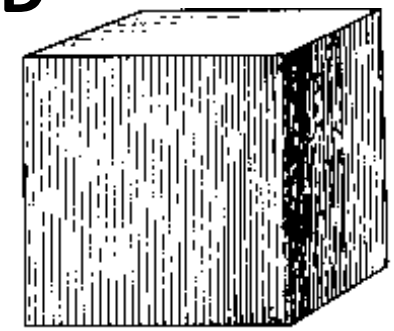

E

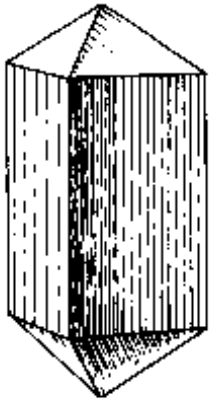

F

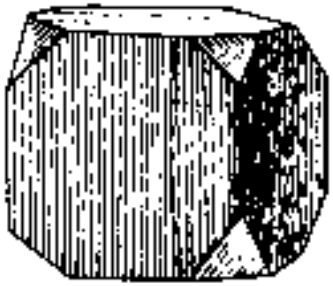

G

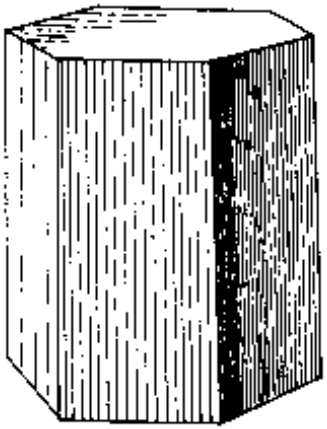

H

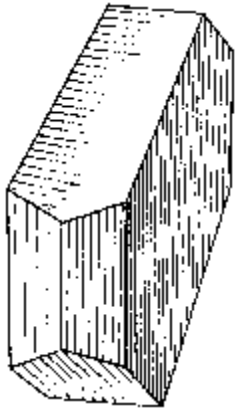